bournemouth symphony orchestra

EXPLORE the Orchestra

Counting with Notes

Below is a table of notes, names and their values.

Notes	Name		Value
𝅝	Semibreve	Whole note	4 beats
𝅗𝅥	Minim	Half note	2 beats
♩	Crotchet	Quarter note	1 beat
♪	Quaver	Eighth note	½ beat
𝅘𝅥𝅯	Semi-quaver	Sixteenth note	¼ beat
♫	2 Quavers	2 Eighth notes	1 beat
𝅘𝅥𝅯𝅘𝅥𝅯𝅘𝅥𝅯𝅘𝅥𝅯	4 Semi-quavers	4 Sixteenth notes	1 beat

Using the table above, answer these sums:

♩ + ♩ = ____	𝅘𝅥𝅯 + 𝅗𝅥 = ____
𝅘𝅥𝅯 + 𝅘𝅥𝅯 = ____	𝅝 + 𝅘𝅥𝅯 = ____

bournemouth symphony orchestra

EXPLORE the Orchestra

𝅗𝅥 + 𝅗𝅥 = ____	𝅗𝅥 - ♩ = ____
𝅝 - 𝅗𝅥 = ____	𝅝 - 𝅝 = ____
♩ + 𝅗𝅥 = ____	♪ + 𝅝 = ____
𝅝 - ♩ = ____	♩ - ♩ = ____
𝅗𝅥 + 𝅗𝅥 = ____	♩ - ♪ = ____
♪ + ♩ = ____	𝅝 + 𝅘𝅥𝅯 = ____

bournemouth symphony orchestra

EXPLORE the Orchestra

Now create some of your own sums:
